4.2 Unit Rate Practice

Date _____

Name _____

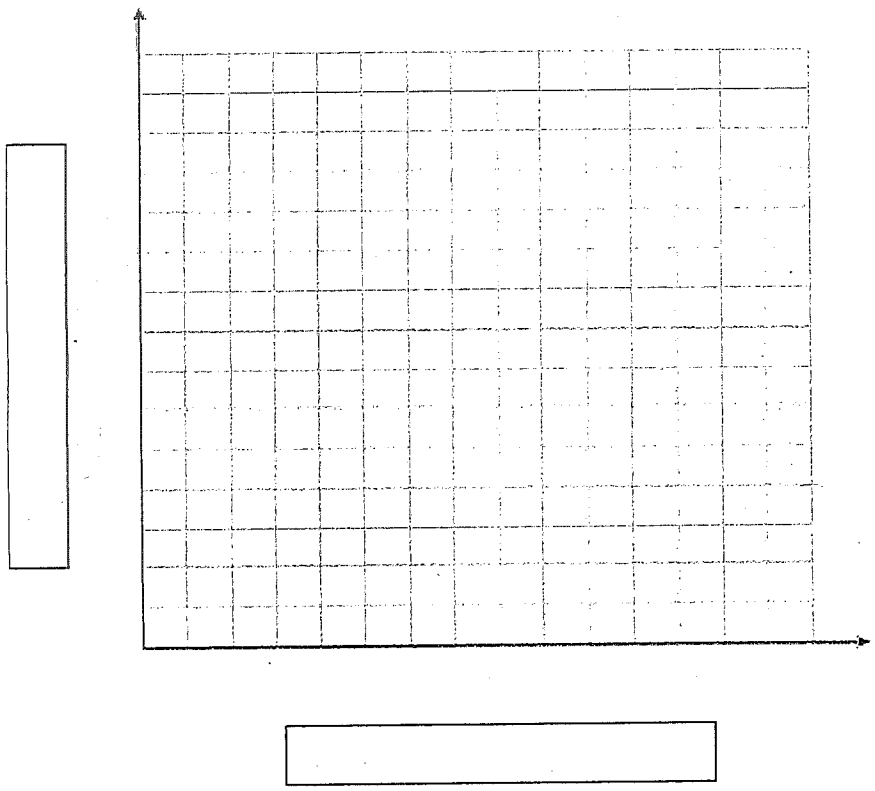

Graph the Equation

There are 2 liters in 5 bottles, how many liters in 10 bottles?

_____

Ratio Table of Values

Find The Unit Rate: _____

Make an Equation _____

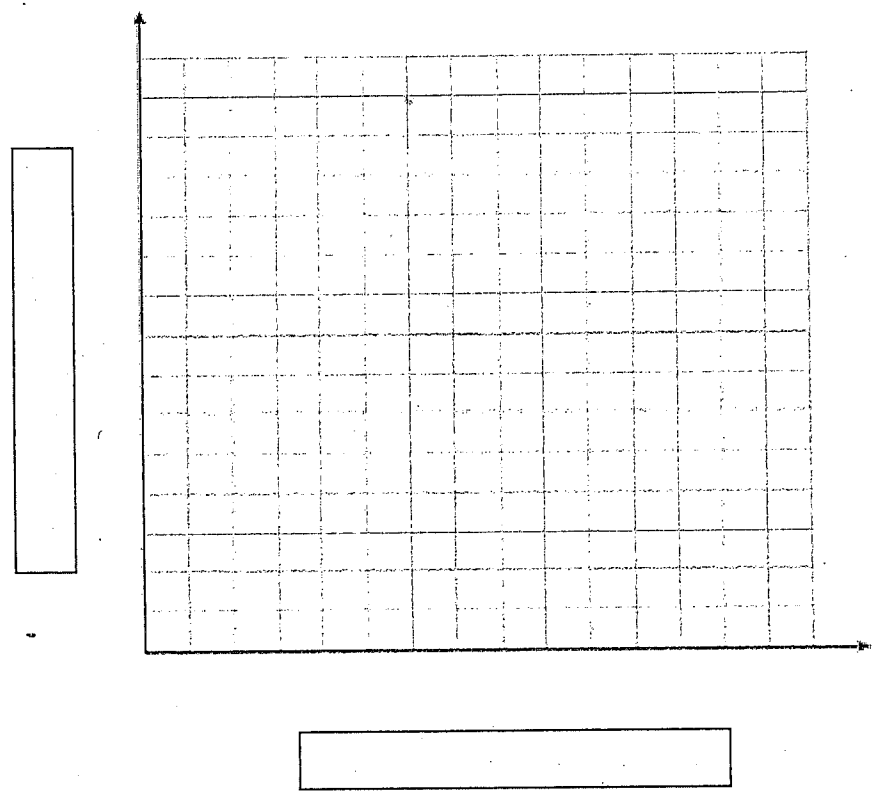

Graph the Equation

Tom hikes 2 miles every 10 minutes, what is his speed in miles per hour? _____ *How far will he hike in 7 hours?* _____

Ratio Table of Values

Find The Unit Rate: _____

Make an Equation _____

Date _____

Name _____

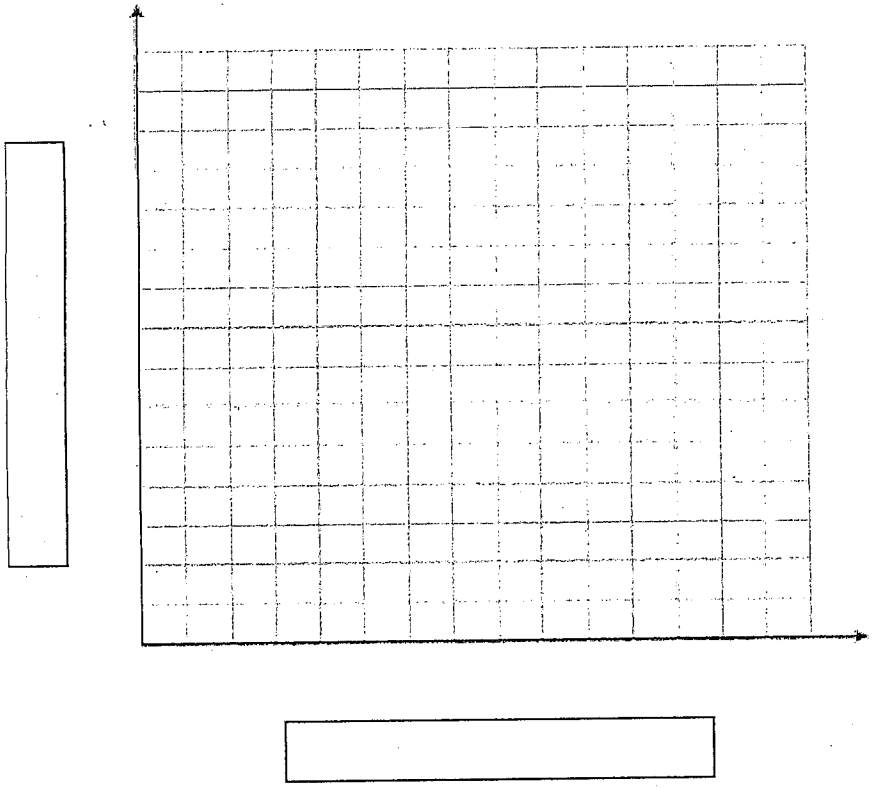

Graph the Equation

You can purchase 2 Sodas for 3 dollars, how much does 6 Sodas cost? _____

Ratio Table of Values

Find The Unit Rate: _____

Make an Equation _____

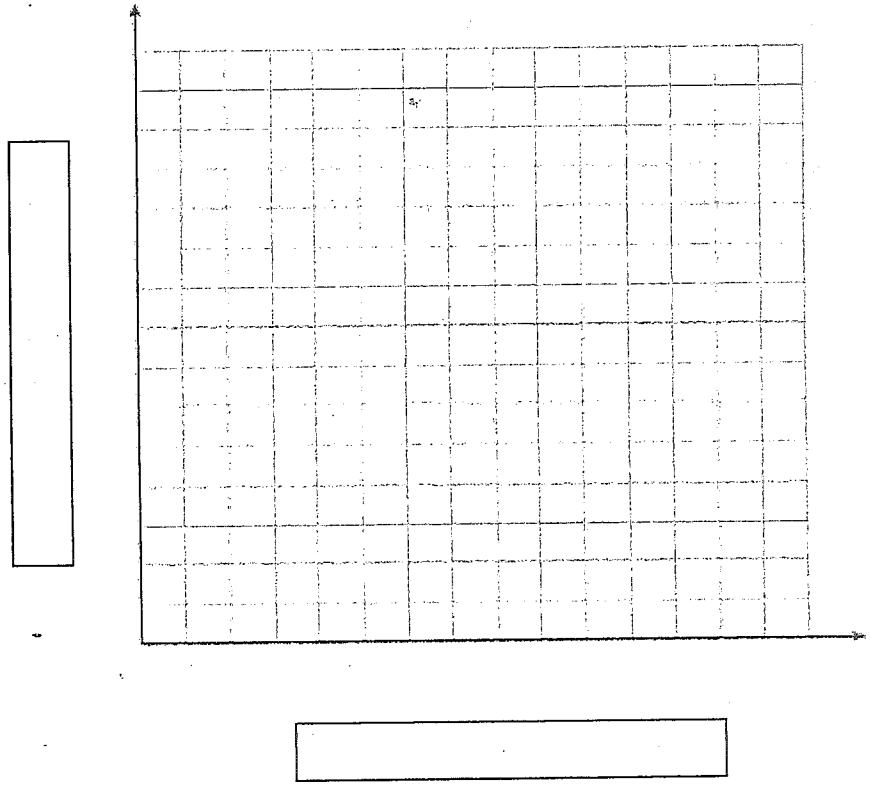

Graph the Equation

William drove 150 miles in 12 hours, how many miles did he drive in 6 hours? _____

Ratio Table of Values

Find The Unit Rate: _____

Make an Equation _____